GEOMETRIJSKA TIJELA I PLOHE
KUGLA

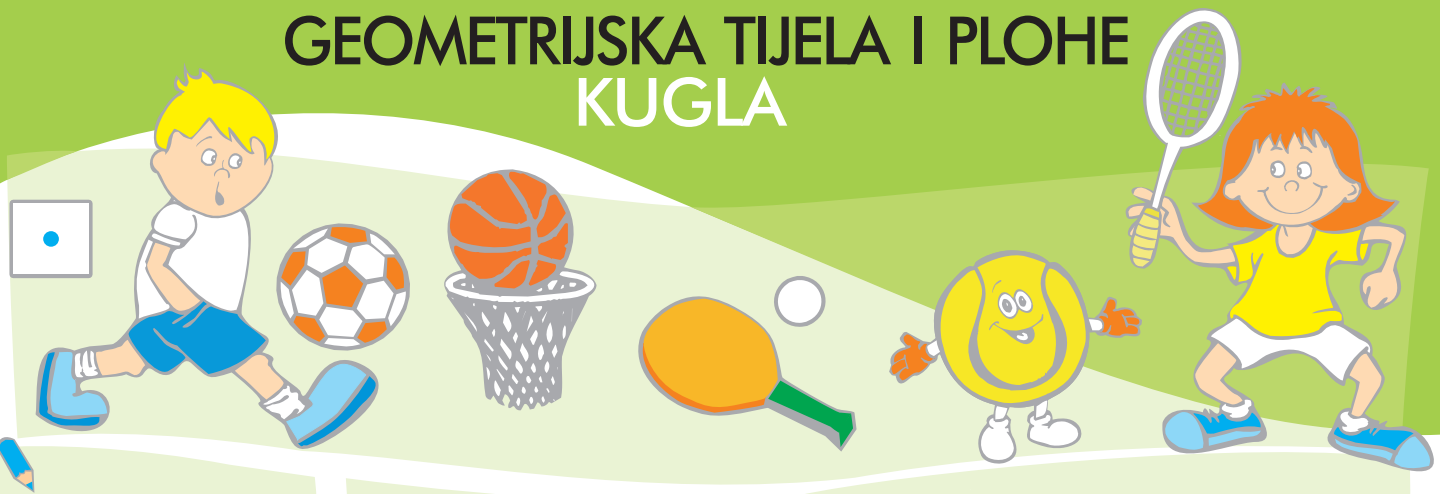

PREKRIŽI PREDMETE KOJI IMAJU OBLIK LOPTE.

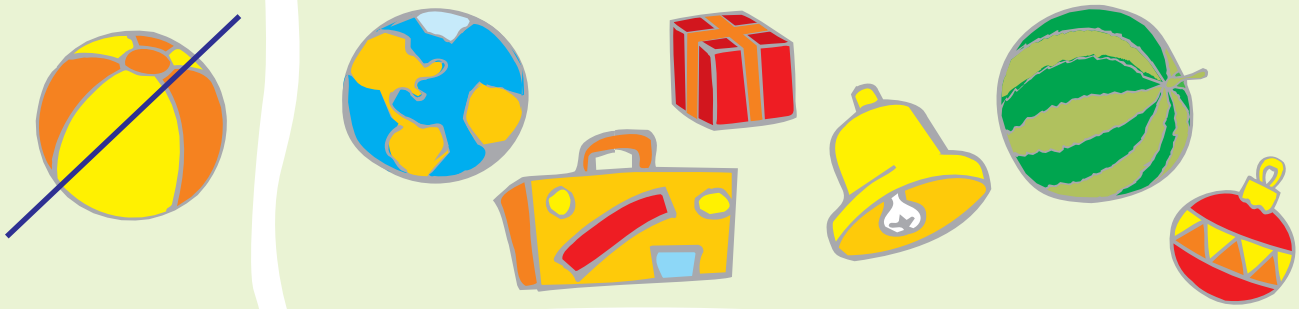

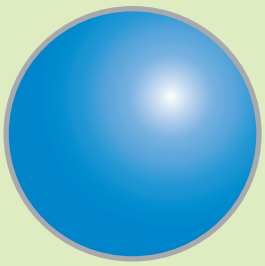

KUGLA

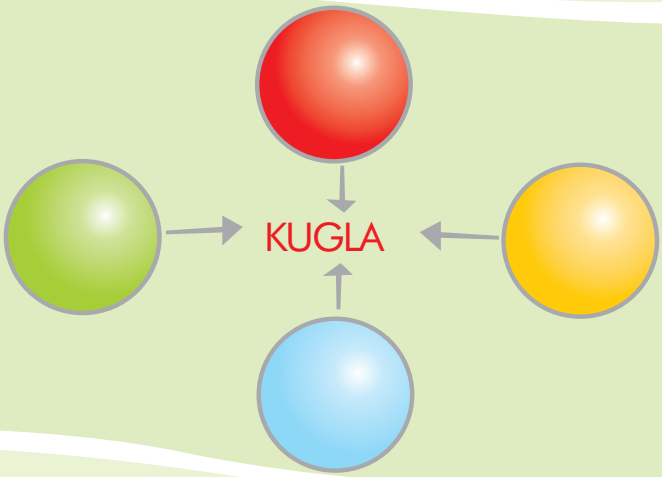

PREKRIŽI KUGLE.

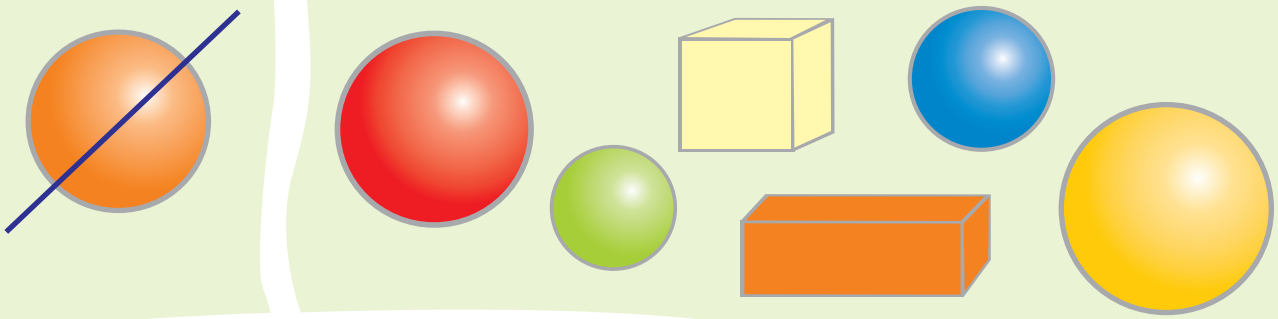

POKUŠAJ NABROJITI JOŠ KOJI PREDMET OBLIKA KUGLE.

KOCKA

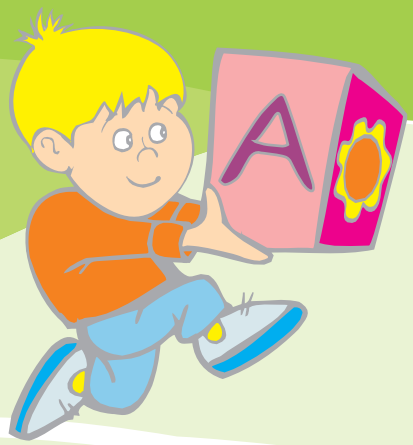

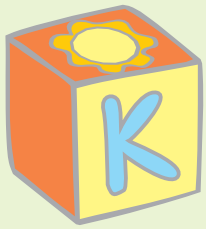

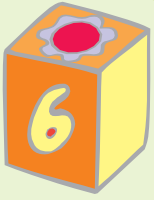

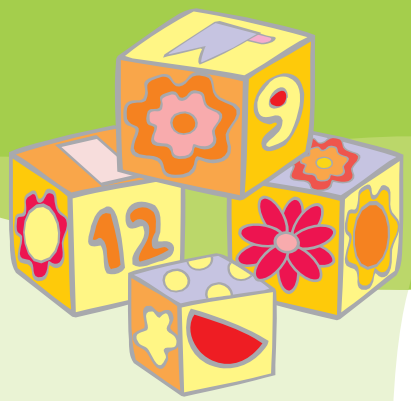

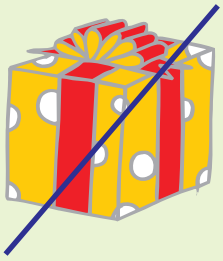

PREKRIŽI PREDMETE OBLIKA KOCKE.

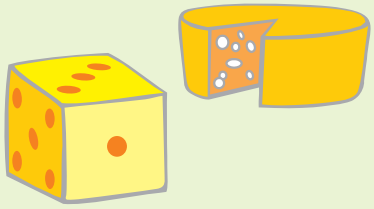

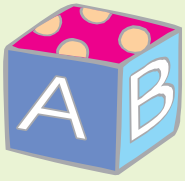

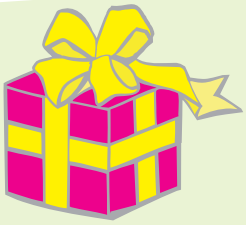

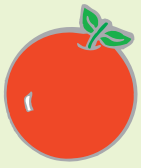

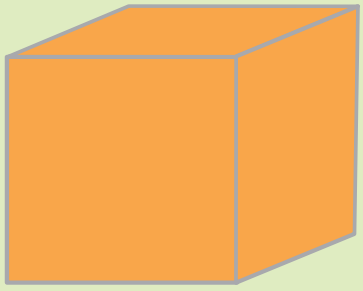

KOCKA

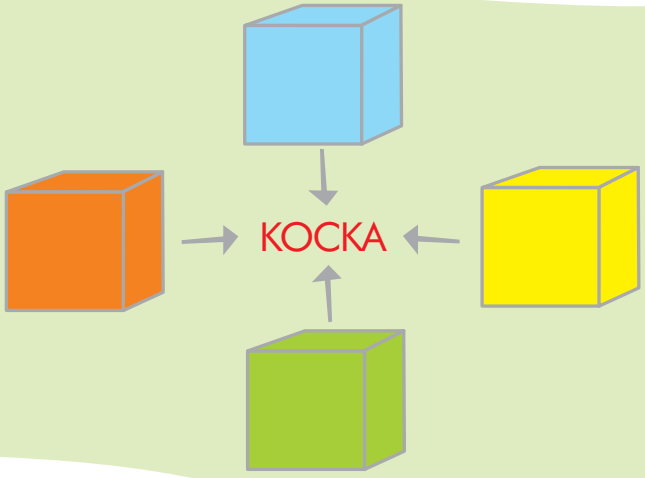

PREKRIŽI KOCKE.

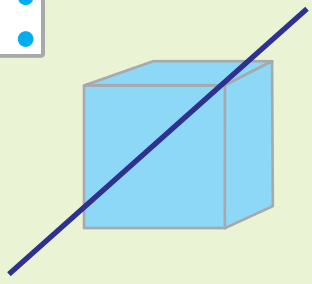

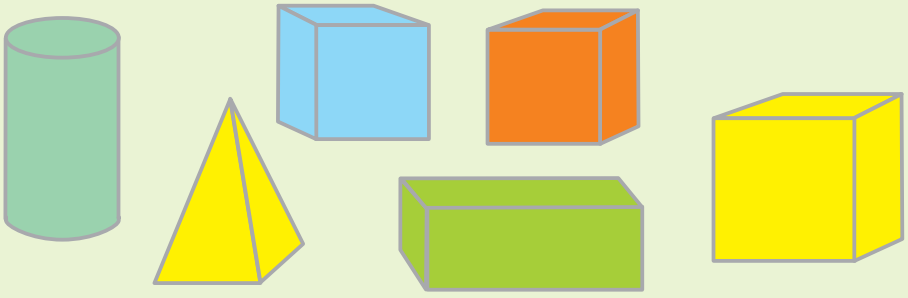

MOŽEŠ LI SE SJETITI JOŠ KOJEG PREDMETA KOJI IMA OBLIK KOCKE?

VALJAK

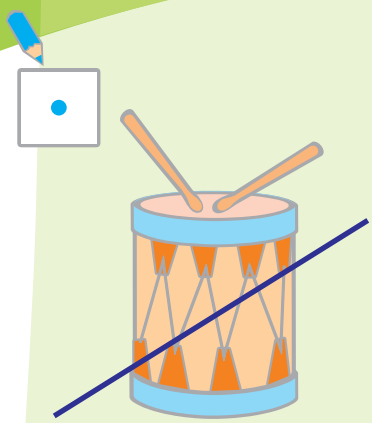

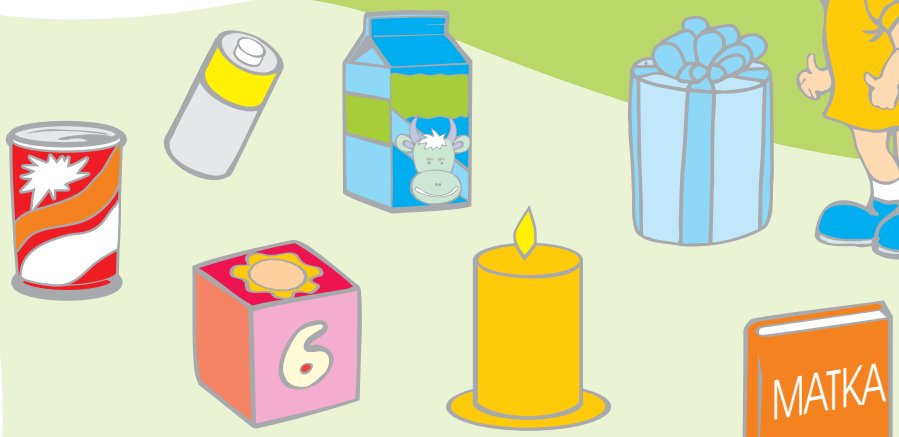

PREKRIŽI PREDMETE OBLIKA BUBNJA.

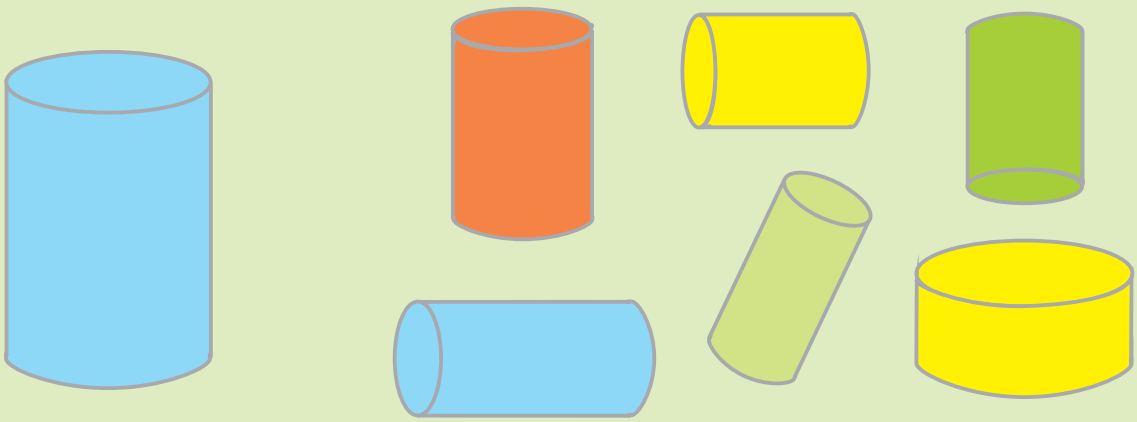

VALJAK

VALJCI

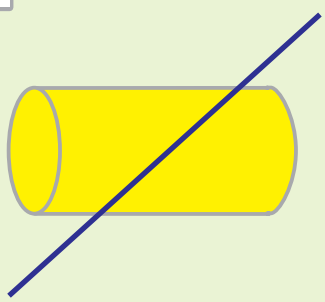

PREKRIŽI VALJKE.

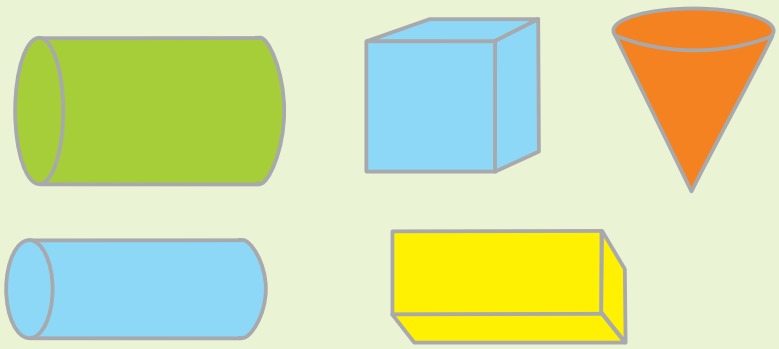

NABROJI PREDMETE KOJI IMAJU OBLIK VALJKA.

KVADAR

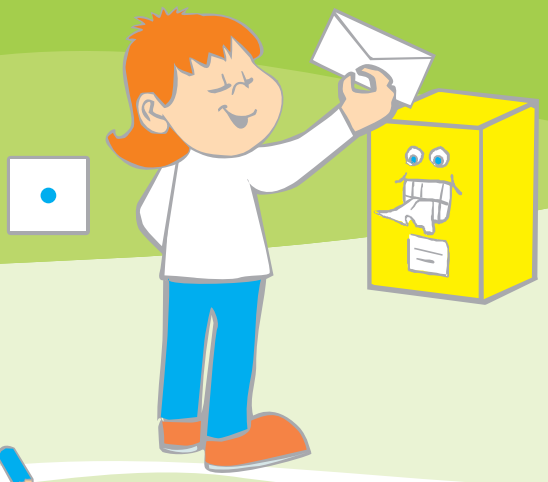

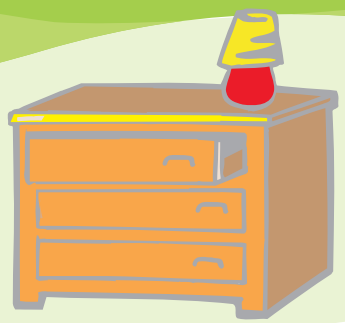

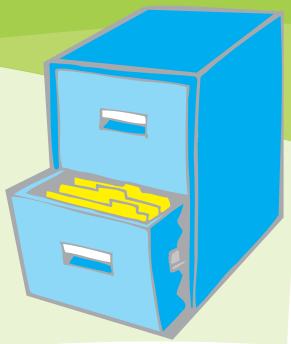

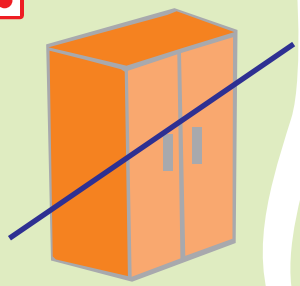

PREKRIŽI PREDMETE OBLIKA ORMARA.

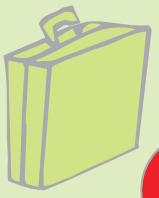

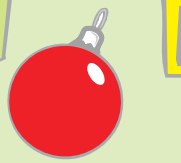

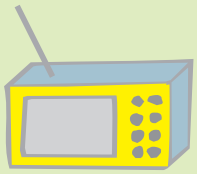

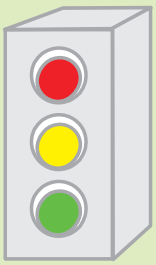

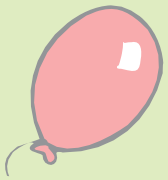

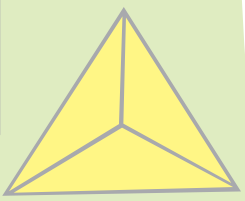

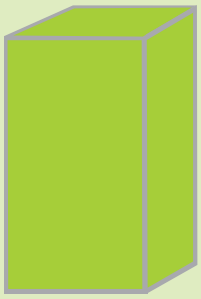

KVADAR

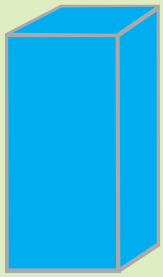

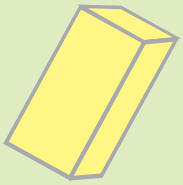

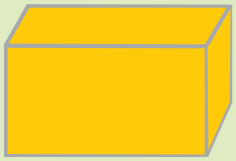

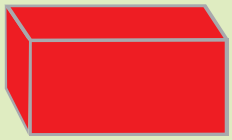

KVADRI

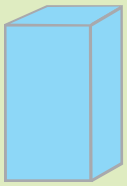

PREKRIŽI KVADRE.

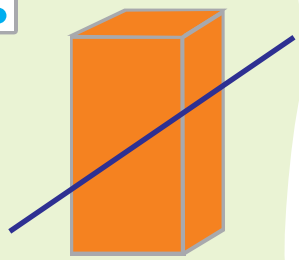

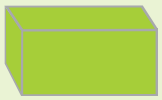

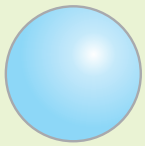

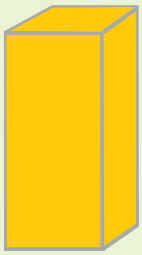

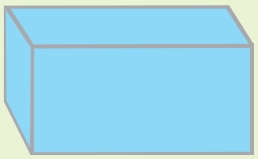

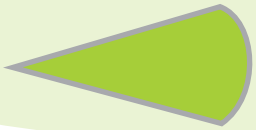

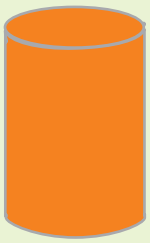

KOJI OBLIK IMA ČOKOLADA?

PIRAMIDA

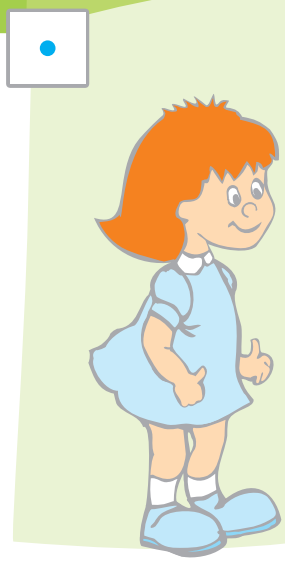

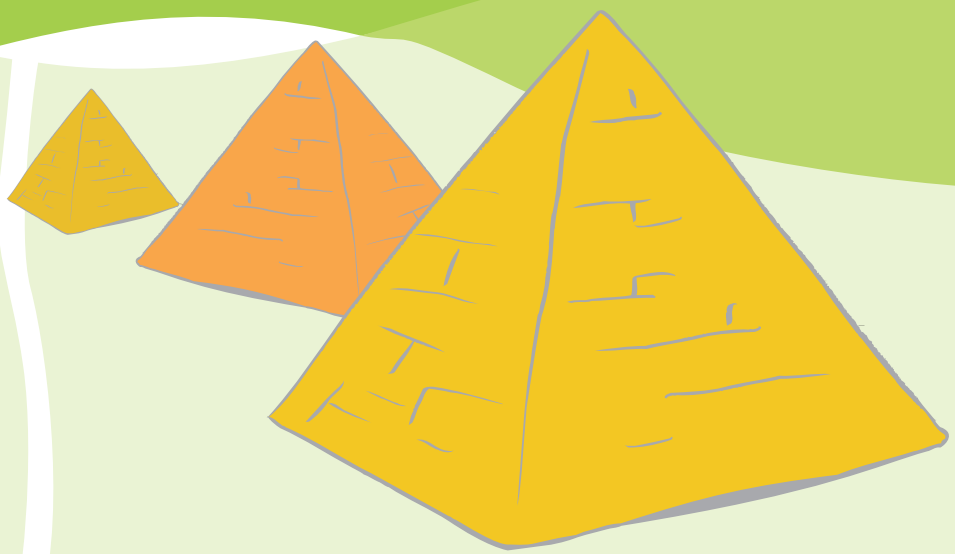

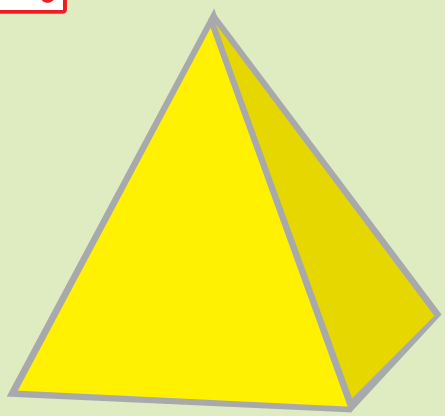

PIRAMIDA

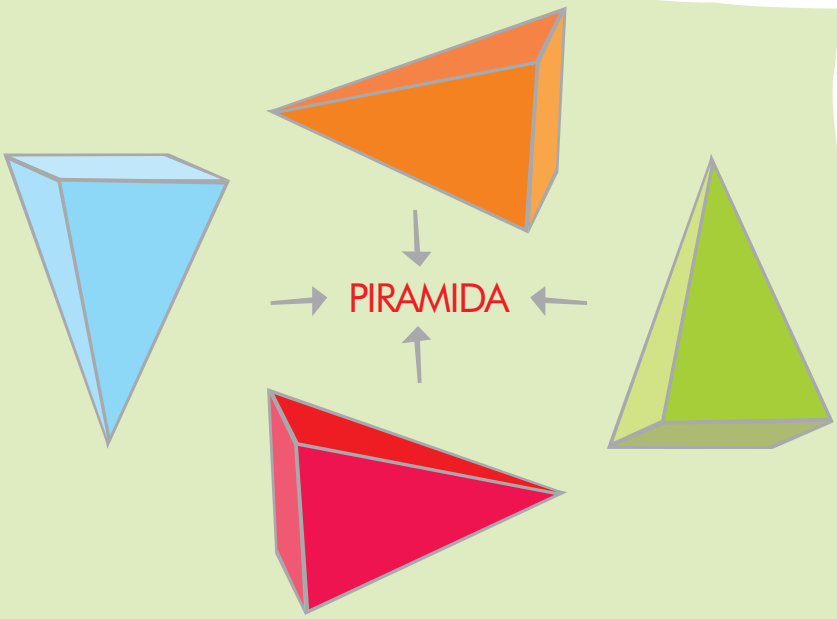

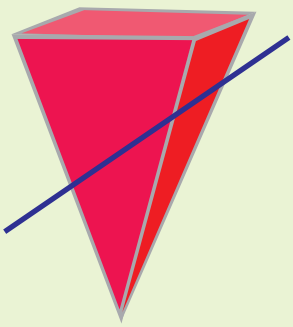

PREKRIŽI PIRAMIDE.

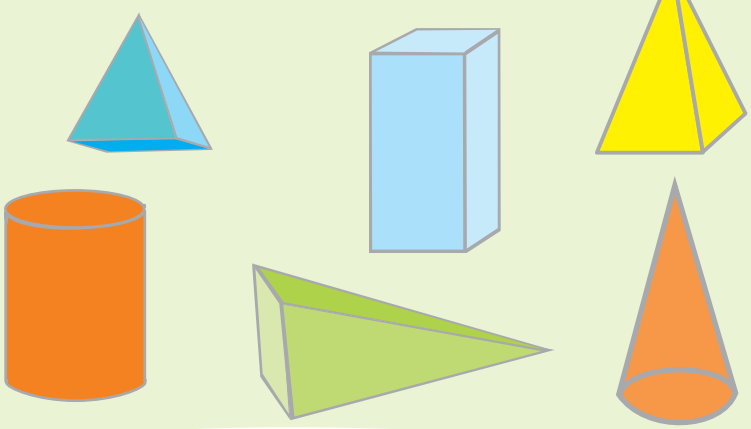