Vizualne mozgalice

1.

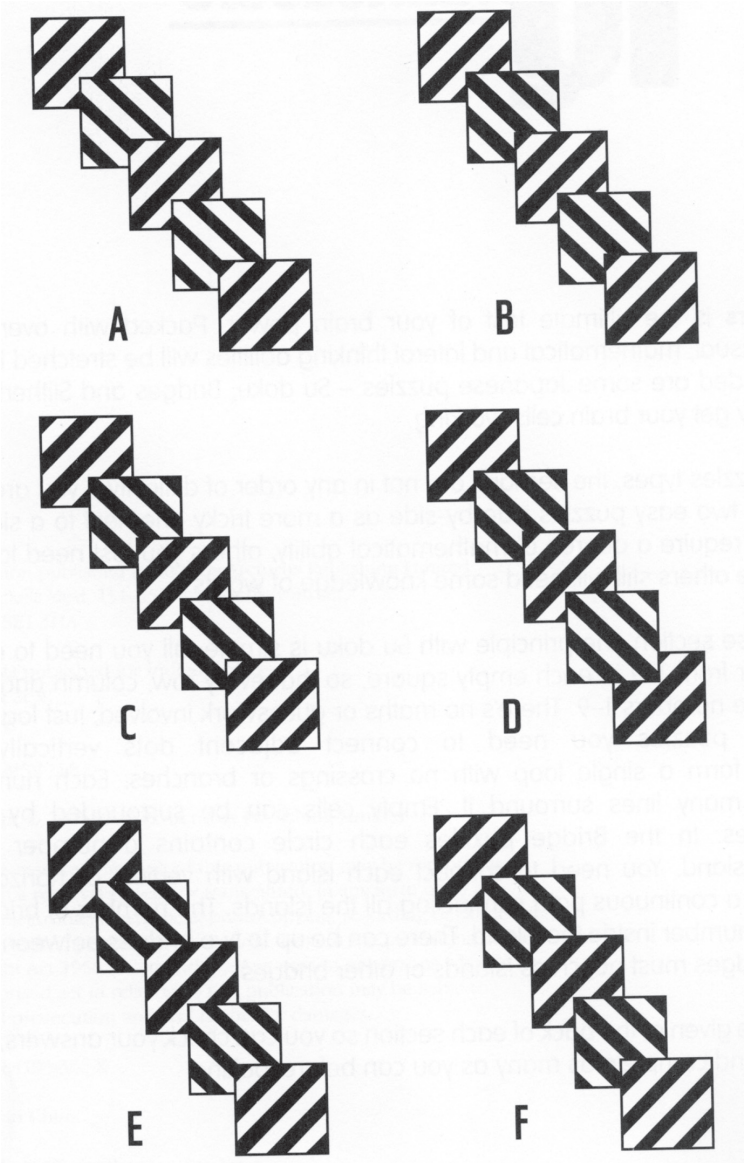

Izbaci uljeza.

2.

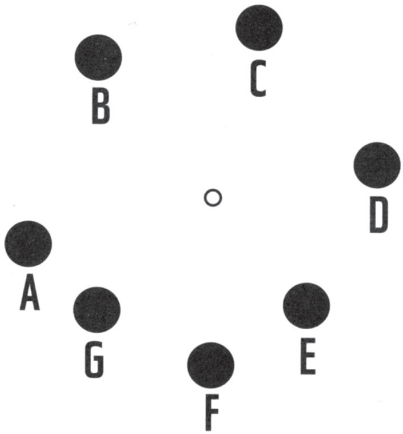

Koja je kuglica najbliža bijeloj, a koja najudaljenija od nje?

3.

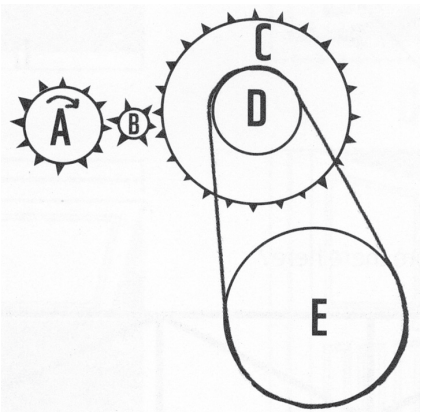

Promjer koloture E dvaput je veći od promjera koloture D. Ako se zupčanik A okrene osam puta u smjeru kazaljke na satu, koliko će se puta zakrenuti kolotura E i u kojem smjeru?

4. Koji od sljedećih likova sadrži najviše trokuta?

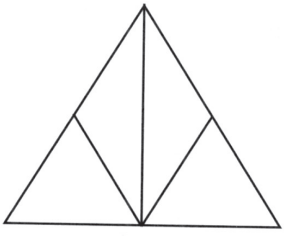

A

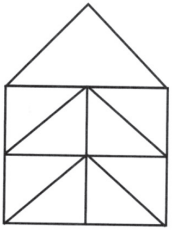

B

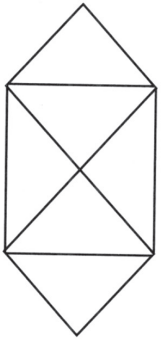

C

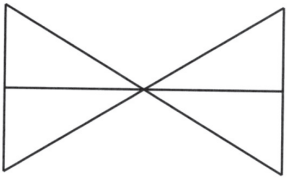

D

5.

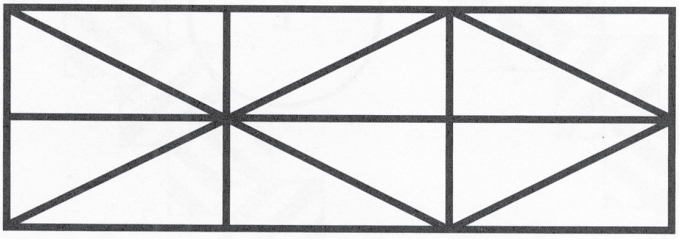

Koliko se trokuta nalazi na slici?

6.

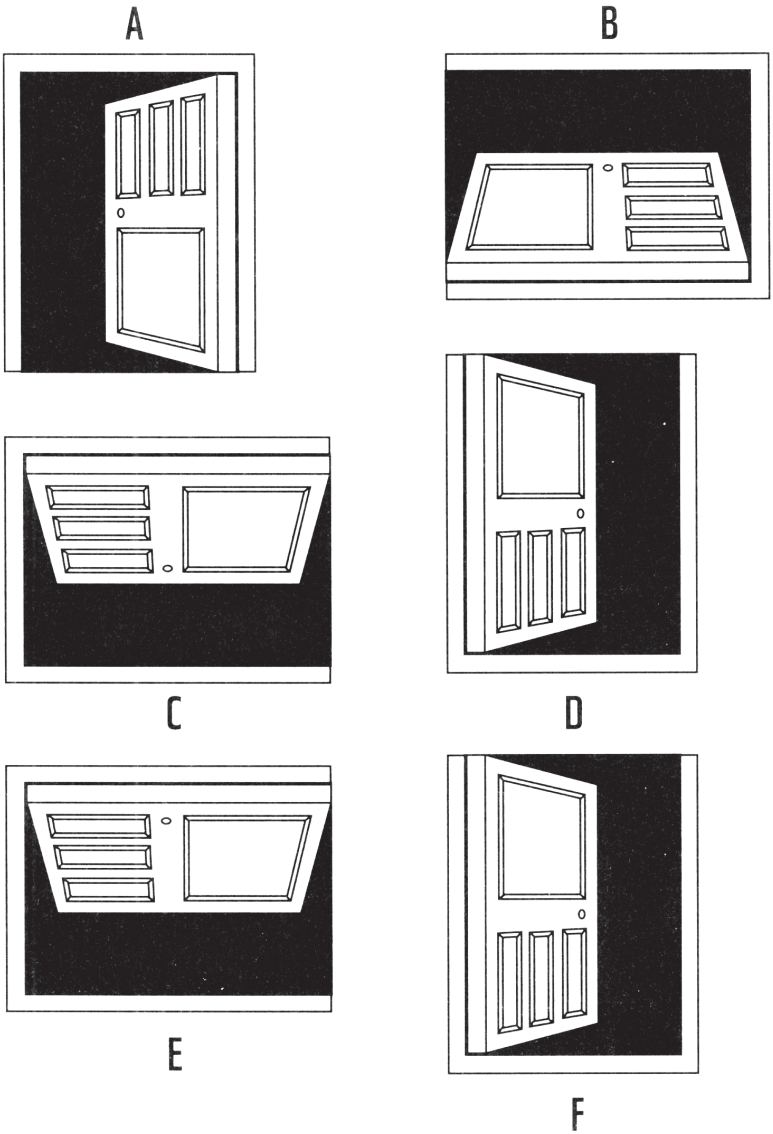

Izbaci uljeza.